1.

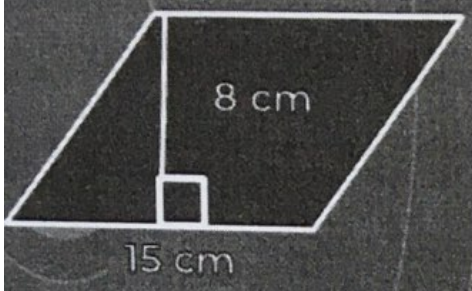

Area = _____

2.

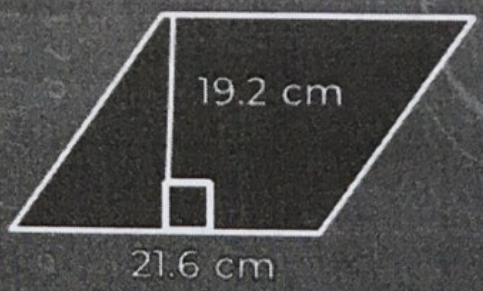

Area = _____

3.

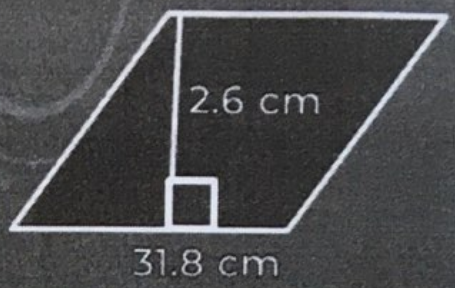

Area = _____

4.

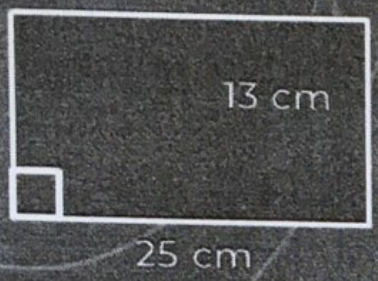

Area = _____

5.

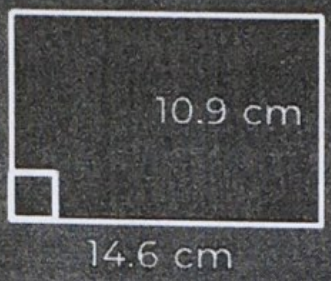

Area = _____

6.

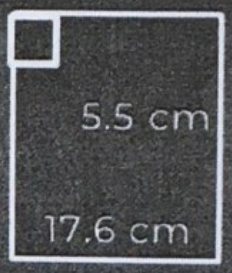

Area = _____

7.

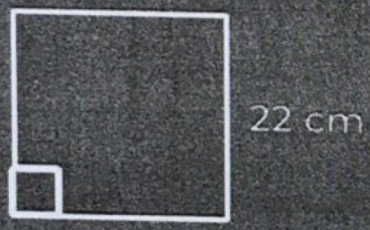

Area = _____

8.

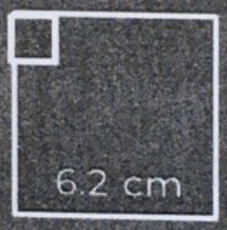

Area = _____

9.

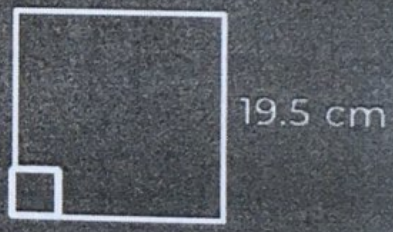

Area = _____